Groups of shapes

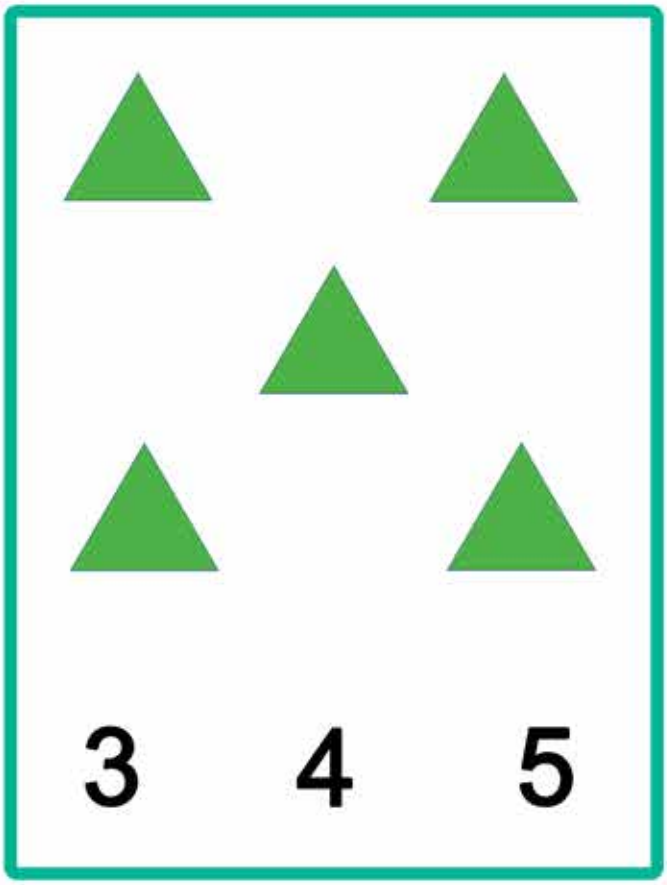

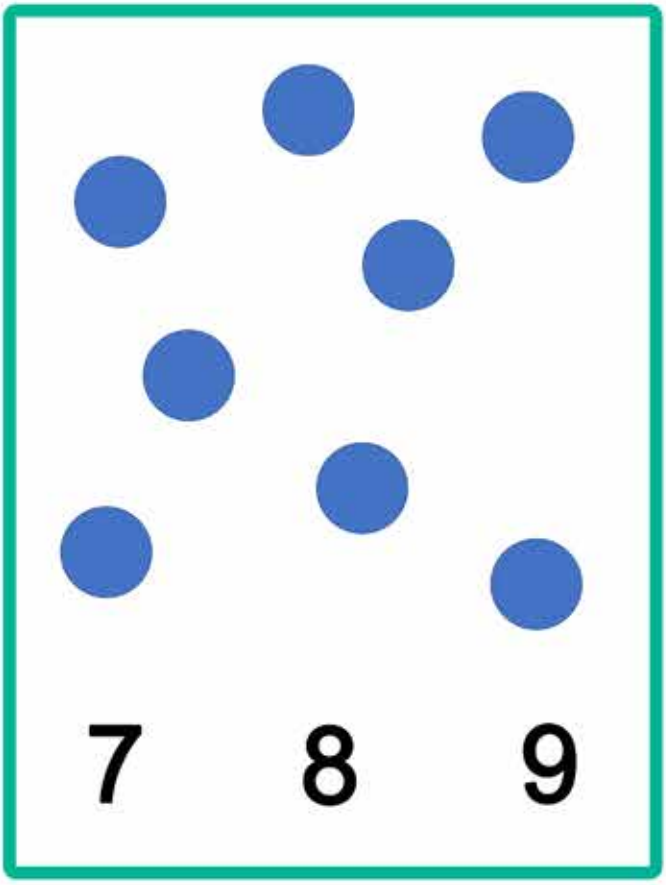

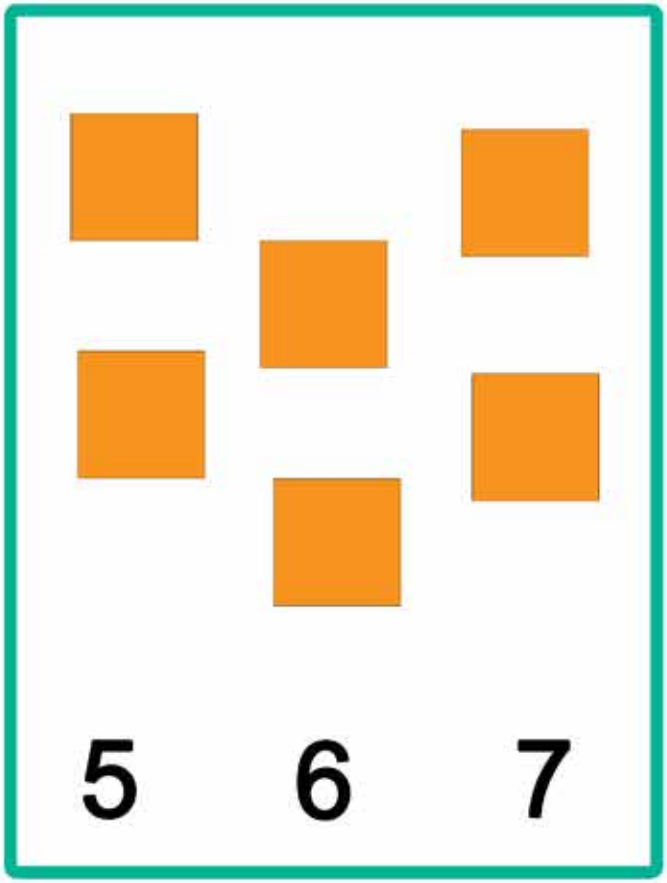

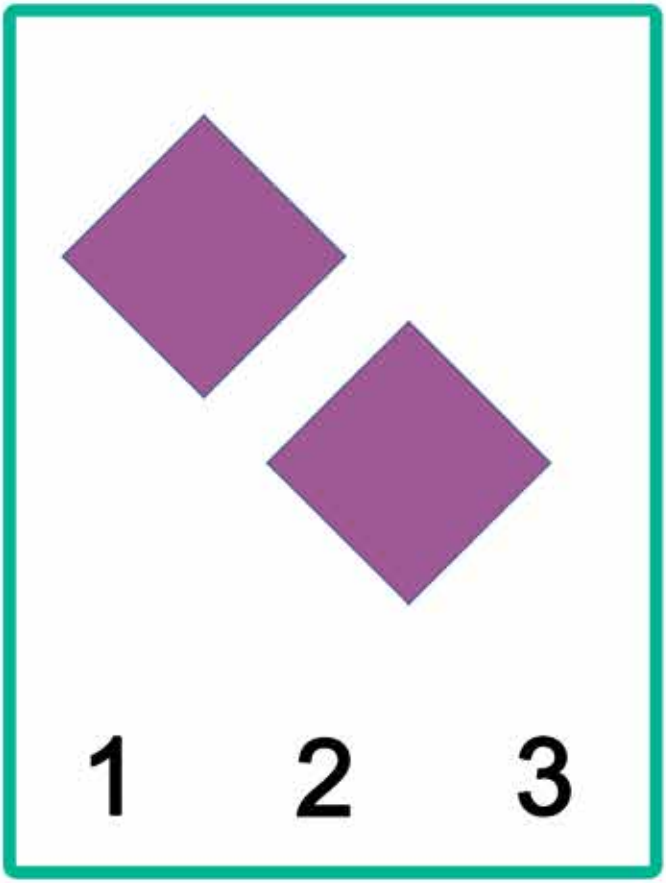

Circle the number that tells you how many shapes are in each group.

All rights reserved, iRainbow Education , iRainbow.co.za